Sant Nirankari Public School Govind Puri
Summer Holiday Homework: Class VI
NUTRITION AND NOURISHMENT

Dear Parents,

We wish you and your child a very happy summer holidays. It's time to enjoy and create a bond with family, friends and relatives. To utilize this time in the most constructive way we have prepared Holiday Homework for the students on the principle of 'learning by doing' for their holistic development.

Some important instructions:

- It's high time for all to be fit and active even by staying at home.
- Daily exercise is must for all.
- Eat healthy and avoid junk food.
- Avoid heavy and oily food and increase intake of fresh fruits and water to keep you well hydrated and energetic.
- Read newspaper daily to enhance your writing skills and vocabulary.
- The holiday homework carries marks.
- All the activities are to be done as instructed.

Healthy food refers to food that contains the right amount of nutrients to keep our body fit. Healthy food is also very delicious as opposed to popular thinking.Healthy food does not only impact our physical health but mental health too. Nowadays, kids need to eat healthy food more than ever. We must encourage good eating habits so that our future generations will be healthy and fit.

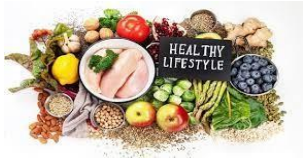

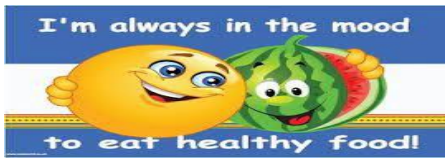

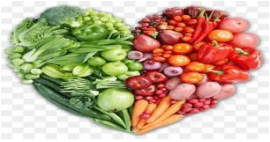

Below are some fun activities on the theme: "Nutrition and Nourishment "

Activity I

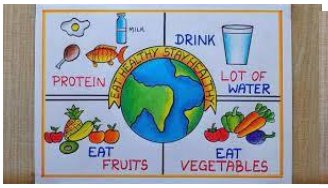

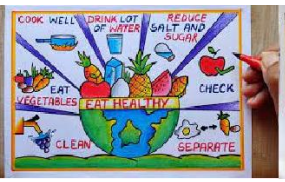

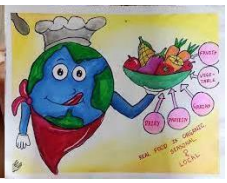

ENGLISH

Draw a poster and write a paragraph (100-150 Words) on 'Say no to Junk Food' Or 'Healthy Eating Habits'

Some examples are shared with you for reference. Use your own imagination.

Activity II SCIENCE

Prepare a diet chart to provide balanced diet to a 10 year old child. With each dish mention the nutrients present in it Ex. Paneer Paratha is rich in proteins and carbohydrates. The diet chart should include food items which are not expensive and are commonly available in your area.

	Breakfast	Snacks	Lunch	Dinner
Monday				
Tuesday				
Wednesday				
Thursday				
Friday				
Saturday				
Sunday				

Activity III SOCIAL SCIENCE

Identify the states that grow following crops – Rice, Wheat, Jowar and Bajra. Mark these states on the political map of India

Activity IV MATHEMATICS

Mathematics			
Ask your friends about their favourite drinks. Collect data and present the same in the following table using the tally mark and draw a pictograph in creative way.			
S.No.	**Favourite Drinks**	**No. of Friends like**	**Tally marks**
1	Milk		
2	Juice		
3	Protein Shake		
4	Green Tea		
5	Lassi		
6	You can add more		

Activity VI

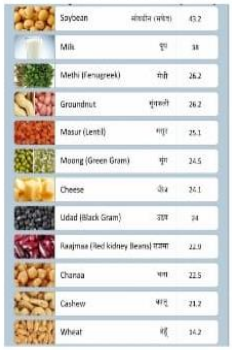

HINDI

गतिविधि के लिए एक शीट पर अपने पसंदीदा फलों और सब्ज़ियों की सूची बनाए व उनके सामने उसमें उपस्थित विटामिन, प्रोटीन और अन्य पोषण तत्वों की जनाकारी लिखे।

Soybean	सोयाबीन (सोयाबीन)	43.2
Milk	दूध	38
Methi (Fenugreek)	मेथी	26.2
Groundnut	मूंगफली	26.2
Masur (Lentil)	मसूर	25.1
Moong (Green Gram)	मूंग	24.5
Cheese	चीज़	24.1
Udad (Black Gram)	उड़द	24
Raajmaa (Red kidney Beans)	राजमा	22.9
Chanaa	चना	22.5
Cashew	काजू	21.2
Wheat	गेहूं	14.2

सहायक चित्र

Activity VII COMPUTER

Prepare a **PPT of at least 3 slides on "Healthy Eating Habits". Share the soft copy of same.**

Activity VIII ART

Make a plate of fruits and vegetables. For making fruits and vegetables use origami.

Summer Assignment 2024-25

विषय: - संस्कृतम्

षष्टवर्गाय ग्रीष्मकालीन गृहकार्यम्(Class - VI)

1.

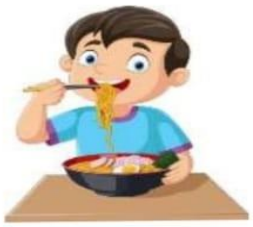

चित्राणि दृष्टवा लट्लकारस्य (वर्तमानकाल) धातुरूपाणि निर्देशानुसारं लिखत - (त्रिषु वचनेषु)

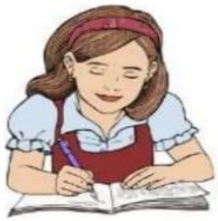

(अ) 'खाद्' धातु: प्रथमपुरुष:

(आ) 'लिख्' धातु: मध्यमपुरुष:

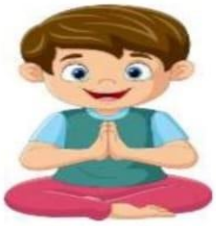

(इ) 'नम्' धातु: उत्तमपुरुष:

2.

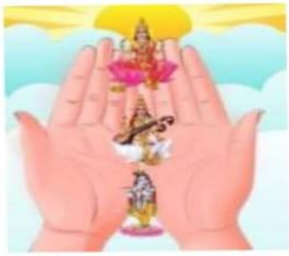

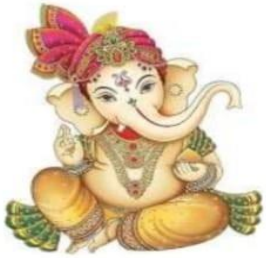

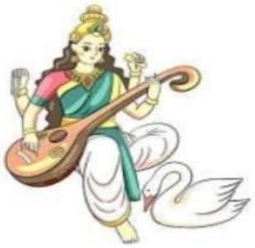

चित्राणि दृष्ट्वा अर्थसहित श्लोकान् लिखत-

3. दैनिकवस्तूनि नामानि संस्कृतभाषायां लिखत। (कोऽपि दश)

वा (अथवा)

मानवशरीरस्य अङ्गानां नामानि चित्रसहितं संस्कृतभाषायां लिखत। (कोऽपि दश)

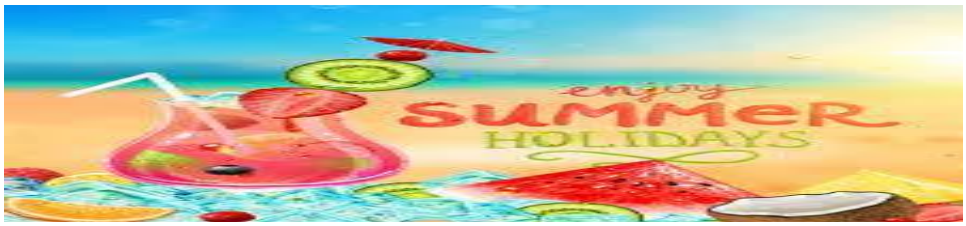

पोषण तत्वम् नामानि चित्र सहितम् लिखत **(A4)**

SANT NIRANKARIPUBLIC SCHOOL, GOVINDPURI
SAMPLE PAPER, SESSION (2024-25)
CLASS- VI
SUBJECT-ENGLISH

TIME :2.5hrs **MM-60**

This paper has been divided into four sections:

SECTION A : READING - 8 MARKS
SECTION B : WRITING - 12 MARKS
SECTION C : GRAMMAR - 20 MARKS
SECTION D : LITERATURE –20 MARKS

GENERAL INSTRUCTIONS:

i. **All questions are compulsory.**
ii. **There should not be any overwriting or cutting**
iii. **Answers should be written neatly.**

SECTION- A (READING)

1. Read the following passage carefully.lines carefully. **[1x4=4 Marks]**

Our ancestors had great difficulty in getting books. Now, our difficulty is what to read. There are books and books but our hours of reading are very few. Therefore, choice becomes essential. We should be very careful about what we read. There are books which poison our lives by suggesting evils. We should keep them at arm's length. We should read only those books which have stood the test of time. Such books are our great classics like the Ramayana and the Gita. They contain the wisdom of oursages and saints. They have appealed to mankind from generation to generation. Reading of such books has ennobling influence on our mind and character. It gives us spiritual enjoyment. These books give us instruction with entertainment. They represent our ancient culture. They set before us high ideals to follow. They are ourbest friends, best guides and the best treasure.

On the basis of your reading of the above passage, answer the questions that follow.

i. We should be selective because
a. there is a great number of books available to us
b. there is scarcity of books
c. there are only bad books in the market
d. none of the above.

ii. We should avoid those books which
a. cost high price
b. come in paperback
c. corrupt our lives by suggesting evils
d. come in more than one volume.

iii. The books which have stood the test of time are called….
a. great books
b. rare books
c. biographies
d. classics.

iv. What are special qualities of classics?
a. They affect our mind in a good way
b. They teach us something great and also entertain us.
c. They help us in our spiritual growth
d. All the above.

2. Read the poem carefully and answer the following questions: [1x4=4 Marks]

Robin sang so sweetly
When the days were bright.
"Thanks to God for summer days!"
He sang with all his might.
Robin sang so sweetly
In the autumn days:
"There is fruit for everyone;
Let us all give praise!"
In the wintry weather
Still we heard his song.
"Some little bird must sing," he said,
"Or winter will seem too long."
When the spring came back again
He sang, "I told you so!
Keep on singing through the winter:
It will always go."

On the basis of your reading of the above poem, answer the questions that follow.

i. When does Robin sing with all his might?
a. in autumn b. in winter c. in spring d. in summer
ii. How does Robin sing?
a. politely b. happily c. sweetly d. sad
iii. …… comes after winter.
iv. Make a sentence using the word- Praise

SECTION- B (WRITING)

3. Write a paragraph on the topic. [1x4= 4 Marks]

Importance of Trees.

Or

My country my pride

4. Suppose you are the Cultural Incharge of the school. Write a notice informing about dance competition to the students.

Or [1x3=3 Marks]

Suppose you are the Art Club Incharge of the school. Write a notice informing about painting competition to the students.

5. Write a letter to your friend congratulating him on securing first position in the class.

Or **[1x5=5 Marks]**

Write a letter to your uncle thanking him for the birthday present that you received.

SECTION- C (GRAMMAR)

6. Select the correct answers from the options given.

i. Which of the following is an abstract noun? [**1 Mark]**

a.Students b. Vegetable c. Mobile d. Honesty

ii. Our grandmother told <u>we</u> an interesting story yesterday. [**1 Mark]**

a. us b. her c. I d. they

iii. "We are planning for a foreign trip this year" is a ……..type of sentence. [**1 Mark]**

a. Interrogative b. Declarative c. Exclamatory d. Imperative

iv. Choose the correct uncountable noun. [**1 Mark]**

a. student b. register c. water d. apple

v. The captain of the ship was very brave, wasn't he? [**1 Mark]**

Identify the type of question given above.

a. eco question b. yes-no question c. rhetorical question d. wh-question

vi. Choose the appropriate question for the given answer: [**1 Mark]**

They will reach to Delhi by 4:00pm.

a. When will they reach to Delhi?

b. When will they reachto Delhi.

c. When were they reach to Delhi?

d. When did they reach to Delhi.

vii. Fill in the blanks choosing the most suitable adjective: [**1 Mark]**

Please have …… more rice, you have not taken much.

a. any b. some c.no d. several

viii. Fill in the blanks choosing the most suitable adverb: [**1 Mark]**

I have …….. finished the book.

a. neatly b. already c. sweetly d. regularly

ix. The sentence "Mohit has won the dance competition" is an example of: [**1 Mark]**

a. Present perfect tense b. Simple Present tense c. Past continuous tense d. Future perfect tense

x. Choose the correct option of a Simple future tense. [**1 Mark]**

a. We shall play. b. We played c. We will be playing d. We play

xi. Fill in the blanks with Simple present tense forms of verb given in bracket. [**1 Mark]**

Aradhya…….. painting in her free time. (do)

a. does b. did c. do d. have done

xii. Fill in the blanks using Future continuous tenseof the verbs given in the bracket. [**1 Mark]**

Ram and Pooja ……for picnic. (go)

a. will be going b. are going c. shall go d. none of them

xiii. Choose the correct negative sentence for-

Radhika scored well in the final term. [**1 Mark]**

a. Radhika do not score well in the final term.
b. Radhika not scored well in the final term.
c. Radhika did not score well in the final term.
d. None of them

xiv. Choose the correct Passive for the given sentence. [**1 Mark]**

My mother is cooking food.
a. Food is being cooked by my mother.
b. Food is cooked by my mother.
c. Food cooked by my mother.
d. All are correct.

xv. Choose the correct Passive for the given sentence. [**1 Mark]**

The chief guest unfurled the flag.
a. The flag was unfurled by the chief guest.
b. The chief guest was unfurled the flag.
c. The flag unfurled by the chief guest.
d. The flag is unfurled by the chief guest.

xvi. Circle the subject and underline the predicate. **[1X2=2 Marks]**

a. Ritu is stitching a new dress.
b. The old picture of my family is misplaced.

xvii. Fill in the blanks using the singular or plural form of the nouns given in brackets. **[1x2=2 Marks]**

a. Ramesh took his flock of……. (sheep) to the hills.
b. I bought a pair of ……(jeans) from the market.

xviii. Fill in the blanks using correct reflexive pronoun. [**1 Mark]**

a. He solved his problem…….

SECTION- D (LITERATURE)

7. Read the following lines carefully and answer the questions that follow. [1x4=4 Marks]

The cherries came forth neath the sun's glowing eye.
Shall I take them? A rosy young girl's eager cry.
'Oh my,yes,you can take,
I've kept them for your sake!'
Low bending its branches, the tree brought them nigh.

i. Name the poem from which these lines have been taken?
ii. What does the word 'nigh' means?
iii. Write two pair of rhyming words from the extract.
iv. Which literary term is used in the above lines.

8. Complete the sentences. (Any two) [1x2=2 Marks]

i. The baby squirrel was annoyed at ……
ii. Ganga is considered a holy river as it was brought down to the earth from…….
iii. The dervish broke his jar because…….

9. Answer any two of the following questions in 20-30 words . **[2x2=4 Marks]**

i. What was the similarity between the husband and the dervish?

ii. Why did Mr.Mocking-bird win the competition?

iii. Why did King Bhagirath choose to do penance?

10. Answer any two of the following questions in 30-40 words. [**3x2=6 Marks]**

i. How did the dervish break his jar?

ii. Why were the Gods not happy with the sons of King Sagara?

iii. What are the consequences of a thunderstorm?

11. **Answer any one of the following questions in 80-100 words.** **[4x1=4 Marks]**

i. Is there any moral in the story 'The Story of River Ganga'?

ii. Do you think that the religious man and the dervish were wrong in having plans about the future? Do you plan your future?

प्रतिदर्श प्रश्न पत्र**–(2024-25)**
विषय **–**हिंदी

कक्षा**-** छठी

निर्धारित समय**- 3**घंटे

सामान्य निर्देश– निम्नलिखित निर्देशों को ध्यानपूर्वक पढिए तथा पालन कीजिए।

- यह प्रश्न पत्र दो भागों में विभाजित किया गया है–खंड “अ और ब” ।
- खंड 'अ' में वस्तुपरक प्रश्न पूछे गए हैं। सभी प्रश्नों में उपप्रश्न दिए गए है।
- खंड 'ब' में वर्णात्मक प्रश्न पूछे गए हैं।
- यथासंभव प्रश्नों के उपभागो के उत्तर क्रमशः लिखिए।

अधिकतम अंक:- 60

खंड ‘अ’ (वस्तुनिष्ठ प्रश्न)

1.निम्नलिखित अपठित गद्यांश को ध्यान से पढ़ें और प्रश्नों का उत्तर दें : (6× 2=12)

क. माउंट एवरेस्ट, जिसे नेपाल में सागरमाथा के नाम से भी जाना जाता है, दुनिया की सबसे ऊँची चोटी है। 8,848 मीटर की प्रभावशाली ऊँचाई पर स्थित, यह दुनिया भर के पर्वतारोहियों और साहसी लोगों के लिए एक प्रतिष्ठित गंतव्य है। माउंट एवरेस्ट पर चढ़ना एक कठिन और चुनौतीपूर्ण उपलब्धि है जिसके लिए महीनों की तैयारी और उच्च स्तर की शारीरिक फिटनेस की आवश्यकता होती है।
शिखर तक की यात्रा लगभग 5,364 मीटर की ऊँचाई पर स्थित बेस कैंप से शुरू होती है। वहाँ से, पर्वतारोही खतरनाक बर्फबारी, खड़ी चट्टानों और अप्रत्याशित मौसम की स्थिति के माध्यम से नेविगेट करते हुए विश्वासघाती आरोहण की एक श्रृंखला शुरू करते हैं। उन्हें कुख्यात खुम्बू आइसफॉल का सामना करना पड़ता है, जो चढ़ाई का लगातार बदलता और खतरनाक हिस्सा है।
जैसे-जैसे पर्वतारोही ऊपर चढ़ते हैं, वे “मृत्यु क्षेत्र” का सामना करते हैं, जो 8,000 मीटर से ऊपर का क्षेत्र है जहाँ ऑक्सीजन का स्तर खतरनाक रूप से कम है, जिससे मानव शरीर के लिए कार्य करना बेहद मुश्किल हो जाता है। इस ऊँचाई पर, पर्वतारोहियों को बीमारी और अन्य जानलेवा स्थितियों का खतरा होता है। इन चुनौतियों के बावजूद, शिखर तक पहुँचने का आकर्षण साहसी लोगों को आकर्षित करता रहता है।

उपरोक्त गद्यांश के आधार पर पूछे गए प्रश्नों के उत्तर लिखिए |

(क) माउंट एवरेस्ट की ऊँचाई कितनी है?
1.8888 किलोमीटर 2. 8848 मीटर
3. 8488 मीटर 4. 8848 किलोमीटर

(ख) माउंट एवरेस्ट को नेपाल में किस नाम से जाना जाता है?
1. माउंट एवरेस्ट 2. मृत्यु स्थान
3. सगरनाथ 4. सागरमाथा

(ग) माउंट एवरेस्ट पर चढ़ने के लिए क्या महत्वपूर्ण है?
1. शारीरिक फिटनेस 2. ऑक्सीजन
3. साहस 4. सही सामान

(घ) माउंट एवरेस्ट पर कहाँ से ऑक्सीजन की कमी हो जाती है ?
1. 5856 मीटर 2. 5634 मीटर
3. 8000 मीटर 4. 8848 मीटर

(ङ) शिखर तक पहुँचने का आकर्षण किन लोगों को आकर्षित करता है?
1. आकर्षित 2. बुद्धिमान

3. साहसी 4. शक्तिशाली

(च) इस गद्यांश के लिए उपयुक्त शीर्षक चुनिए।
1. माउंट एवरेस्ट का शिकार 2. पर्वत
3. मृत्यु का पर्वत 4. चुनौतियों का शिकार

ख.निम्नलिखित गद्यांश को ध्यानपूर्वक पढ़कर प्रश्नों के उत्तर विकल्पों में से चुनिए।
"झाँसी की रानी लक्ष्मीबाई को घुड़सवारी के साथ-साथ घोड़ों की भी अच्छी परख थी एक बार घोड़े को एक व्यापारी रानी के दरबार में ले आया उसके पास एक जैसे दिखने वाले दो घोड़े थे। उसे विश्वास था की रानी दोनों घोड़ो का एक दम लगाएंगी मगर रानी ने कुछ देर देखने के पश्चात एक घोड़े का दाम एक हजार और दूसरे घोड़े का दाम मात्र पचास रूपए लगाया । व्यापारी ने आश्चर्य चकित होकर रानी से पूछा रानी जी दोनों घोड़े की शक्ल रंग कद – काटी में कोई भी फ़र्क नहीं है। फिर भी आपने दाम में इतना फ़र्क क्यों कर दिया। रानी ने कहा जिस घोड़े का दाम मैंने एक हजार लगाया है, वह उत्तम कोटि का स्वास्थ घोड़ा है, और जिस घोड़े का दाम मैंने पचास रूपए लगाया है, वह किसी रोग का शिकार है और उसकी उम्र भी कम है। हैरानी की सूझ–बूझ और बुद्धिमानी को देखकर व्यापारी बहुत प्रभावित हुआ"।

(क) व्यापारी क्या लेकर दरबार में आया ?
1 घोड़ा 2. दो घोड़े
3. संदूक 4. शस्त्र

(ख) रानी ने दूसरे घोड़े का दाम क्या लगाया ?
1. तीस रुपए 2. एक हजार
3. सौ रुपए 4. एक हजार पचास रूपए

(ग) पहले घोड़े में क्या खास बात थी?
1. निम्न कोटि का स्वस्थ घोड़ा
2. उच्च कोटि का अस्वस्थ घोड़ा
3. उत्तम घोड़ा
4. उच्च कोटि का स्वस्थ घोड़ा

(घ) गद्यांश के लिए उचित शिक्षक छाँटिए ।
1. दो घोड़े
2. रानी की सूझ बूझ
3. घोड़े की सूझ बूझ
4. घुड़सवार रानी

(ड़) "उत्तम" शब्द का विलोम।
1. अधम 2. स्वस्थ
3. बुरा 4. गंदा

(च) व्यापारी क्या देखकर प्रभावित हुआ?
1. कायरता 2. बुद्धिमानी
3. सूझ – बूझ 4. स्वास्थ

प्रश्न **2** **(** व्यावहारिक व्याकरण **)** (1×12=12)
(क) स्थानीय क्षेत्र में बोले जाने वाली भाषा क्या कहलाती है**?**

1. बोली 2. लिपि
3. भाषा 4. स्वर

(ख) क्या भाषा के शुद्ध और अशुद्ध रूप का ज्ञान कराता हैं?
1. व्याकरण 2. मानक भाषा
3. भाषा 4. वर्ण विचार

(ग) स्वर के बाद स्वर आने पर उसमें हुए परिवर्तन को क्या कहते हैं?
1. संधि 2. संधि विच्छेद
3. वर्ण 4. स्वर संधि

(घ) विभिन्न ध्वनियों के मेल से बने अर्थवान एवं व्यवस्थित समूह को क्या कहते हैं?
1. वर्णमाला 2. तत्सम शब्द
3. शब्द 4. योगिक शब्द

(ड़) इनमें से "पृथ्वी" का कौन सा पर्यायवाची नहीं है?
1. दधरा 2. वसुधा
3. धरती 4. अनुराग

(च) अतिरिक्त में से उपसर्ग और मूल शब्द अलग कीजिए।
1. अ + तारिक 2. आती+ रिक्त
3. अति + रिक्त 4. अति+ कत

(छ) रेखांकित संज्ञा शब्द का भेद बताओ।
वाराणसी में गंगा का सौंदर्य <u>अद्भुत</u> है।
1. जातिवाचक संज्ञा 2. भाववाचक संज्ञा
3. द्रव्यवाचक संज्ञा 4. व्यक्तिवाचक संज्ञा

(ज) नर + ईश्वर= नरेश्वर किसका उदहारण है?
1. दीर्घ संधि 2. गुण संधि
3. स्वर संधि 4. यण संधि

(झ) "दुर्बल" का सही संधि विच्छेद कीजिए।
1. दूः+बल 2. दुर+बल
3. दु +बला 4. दुः+बल

(ट) ध्यान रसोई से खान स्वयं लाया है।
उपयुक्त वाक्य में कारक का कौन सा भेद है?
1. अपादान कारक 2. अधिकरण कारक
3. संबंध कारक 4. कर्म कारक

(ठ) <u>जैसा</u> बोओगे <u>वैसा</u> काटोगे।
रेखांकित सर्वनाम शब्दों का भेद बताइए।
1. संबंध सर्वनाम 2. निश्चय सर्वनाम
3. अनिश्चय सर्वनाम 4. पुरुषवाचक सर्वनाम

(ड) "पूजा सो रही है।" वाक्य में काल का कौन सा भेद है?
1. भूतकाल 2. भविष्य काल

3. वर्तमान काल 4. इनमें से कोई नहीं

(पाठयपुस्तक)

प्रश्न 3. पठित पाठों के आधार पर निम्नलिखित प्रश्नों के उत्तर एक वाक्य में दीजिए। (1×4=4)

क. हमें डॉक्टर के पास जानें से बचने के लिए क्या करना चाहिए?
ख. क्या देखकर लेखक का जी ललचा गया?
ग. रानी ने राजकुमारी चौबोला को किस खेल में हरा दिया?
घ. राजा का स्वभाव कैसा था?

प्रश्न 4. पठित कविताओं के आधार पर निम्नलिखित प्रश्नों के उत्तर एक वाक्य में दीजिए। (1×4=4)

क. उपवन में कौन भ्रमण कर रहा था?
ख. समय की चाल कैसी मानी गई है?
ग. प्रभात कविता के कवि का नाम बताओ ।
घ. हंस क्यों गिर पड़ा?

प्रश्न 5. बाल रामायण के आधार पर निम्नलिखित प्रश्नों के उत्तर एक वाक्य में दीजिए - (1×4=4)

क. राजा दशरथ की तीन रानियों ने किन-किन पुत्रों को जन्म दिया?
ख. कैकयी ने राजा दशरथ से कौन से दो वरदान माँगे?
ग. मंथरा कौन थी?
घ. कैकई के वरदानों को सुनकर राजा दशरथ की क्या दशा हुई?

प्रश्न 6. "आजकल शिक्षित समाज में विटामिन और प्रोटीन के शब्दों में विचार करने की प्रवृत्ति हो गई है" - तात्पर्य समझाइए। (3×1=3)

प्रश्न 7. समय की तेज़ चाल को कौन रोक रहा है? (3×1=3)
प्रश्न 8. अयोध्या नगरी की सुन्दरता का वर्णन अपने शब्दों में कीजिए। (2×1=2)

(रचनात्मक लेखन)

प्रश्र 9. किसी एक विषय पर अनुच्छेद लेखन कीजिए। (4×1=4)

"मेरा जीवन लक्ष्य" अथवा "आशा और निराशा"

प्रश्न 10. अपने मोहल्ले की सफ़ाई हेतु स्वास्थ्य अधिकारी को पत्र लिखिए। (3×1=3)

अथवा

अपने मित्र को जन्मदिन की बधाई देने हेतु पत्र लिखिए ।

प्रश्र 11. कक्षा में अनुशासन स्थापित करने के विषय पर कक्षा मॉनीटर और विद्यालय के प्रधानाचार्य के बीच हुई बातचीत को संवाद के रूप में लिखिए। (3×1=3)

अथवा

दो दोस्तों के बीच जीवन लक्ष्य को लेकर संवाद लेखन कीजिए।

प्रश्न 12. छाते की बिक्री बढ़ाने के लिए एक सुंदर और आकर्षक विज्ञापन लगभग 40 शब्दों में तैयार कीजिए। (3×1=3)

अथवा

स्कूल बैग की बिक्री बढ़ाने के लिए सुंदर और आकर्षक विज्ञापन लगभग 40 शब्दों में तैयार कीजिए।

प्रश्न 13.

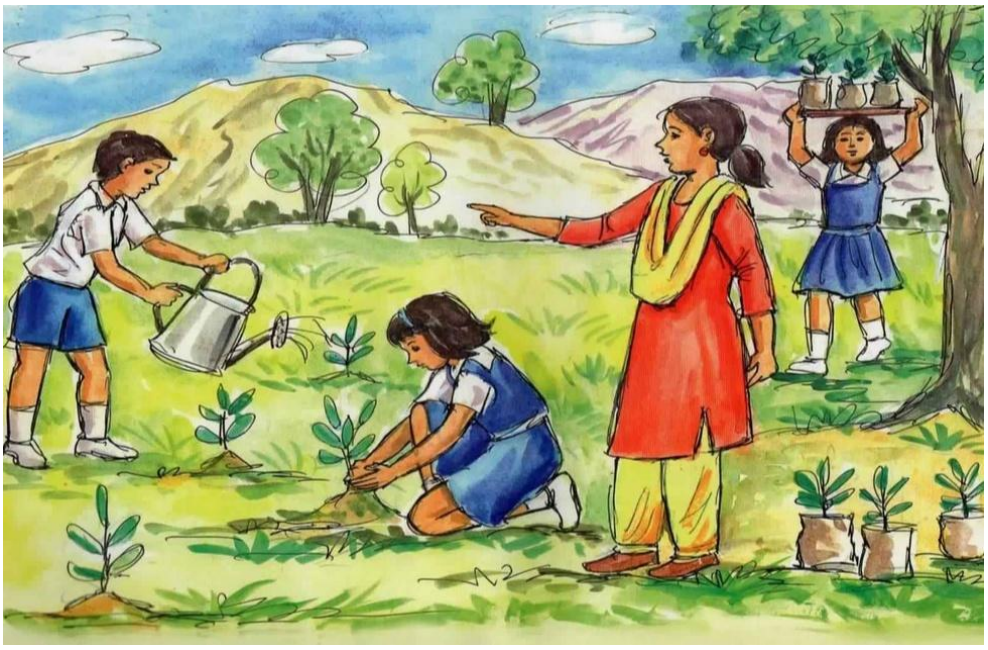

नीचे दिए गए चित्र को देखकर लगभग 60 शब्दों में इसका वर्णन कीजिए - (3×1=3)

SUMMER HOLIDAY HOMEWORK (2024-25)
CLASS: VI
SUBJECT: MATHEMATICS
SAMPLE PAPER

TIME: 2.5 HRS **M.M:60**

GENERAL INSTRUCTIONS:

- This Question paper has Four sections: A, B, C and D.
- Section A has 26 MCQ carrying 1 mark each.
- Section B has 6 questions carrying 2 marks each.
- Section C has 4 questions carrying 3 marks each.
- Section D has 2 questions carrying 5 marks each.

SECTION-A(1x26 =26)

Q1. Multiple choice questions:

i. The smallest 4 digit number is _____.
   a. 100 b. 9999 c. 1099 d. 1000

ii. The smallest prime number is_____.
   a. 0 b. 1 c. 2 d. None

iii. Write Two lakh nine hundred six in number _____.
   a. 200906 b. 209006 c. 29006 d. None

iv. The Successor of 93579 is _____.
   a. 93578 b. 93570 c. 93580 d. 103579

v. The straight angle is _____ right angle.
   a. One b. Two c. Three d. Four

vi. The Sum of any two odd number is an _____ number.
   a. Odd b. Even c. Prime d. None

vii. How many lines can be drawn through a given point?
   a. One b. Two c. Infinite d. None

viii. A figure which ends at the starting point is called a _____ figure.
   a. Closed b. Open c. Polygon d. None

ix. The Coefficient of x in -7xyz is _____.
   a. -7 b. -7y c. 7yz d. -7yz

x. The smallest whole number is ____.
   a. 0 b. 1 c. 2 d. 3

xi. A polygon with 6 sides is called a _____.

a. Triangle b. Hexagon c. Pentagon d. None

xii. Numbers which are divisible by 2 are called _____ numbers.

a. Odd b. Even c. Prime d. Composite

xiii. _____ is neither prime nor composite number.

a. 0 b. 1 c. 2 d. 3

xiv. 239 + 678 = 678 + 239 is a _____ property of whole number.

a. Closure b. Commutative c. Associative d. Additive

xv. 67 x 78 x 344 x 0 = _____.

a. 345678 b. 89765 c. 0 d. None

xvi. Which of the following numbers are divisible by 9?

a. 305450 b. 10035 c. 21341 d. 987000

xvii. The H.C.F of 12 and 18 is ____.

a. 2 b. 6 c. 18 d. 3

xviii. Using tally marks, which one of the following represents the number 5?

a. IIIII b. ✓✓✓✓✓ c. ~~IIII~~ d. ~~III~~

xix. If ☺ represent 4 students then ☺☺☺ represent _____ students.

a. 6 b. 8 c. 12 d. 10

xx. The predecessor of -32 is_____.

a. -31 b. -33 c. 34 d. None

xxi. A _____ has two end points.

a. Ray b. Line c. Line Segment d. None

xxii. (- 84) ÷ (_____) = - 12

a. 8 b. 7 c. – 7 d. - 8

xxiii. Three or more points in a plane are always _____-.

a. Collinear b. Non-collinear c. Angular d. None

xxiv. The additive inverse of -5 is _____.

a. -5 b. -4 c. 5 d. None

xxv. The sum of 36 and (-52) is _____.

a. -88 b. 16 c. -16 d. 88

xxvi. An expression having two terms is called a _____.

a. Monomial b. Binomial c. Trinomial d. None

SECTION-B(2x6 =12)

Q2. Find the prime factorization of 72.

Q3. Find the sum by suitable rearrangement:

127 + 96 + 73

Q4. Give two examples of parallel lines from your daily life.

Q5. Using number line, Find (-3) + (-4)

Q6. Write the number name in International system of numeration:

402385146

Q7. If a =2, b = -1 and c = 3, then find the value of 2ab + 3bc + 5ac

SECTION-C (3x4=12)

Q8. The sum of two integers is -440. If one of them is 179, find the other.

Q9. The HCF and LCM of two numbers are 4 and 48 respectively. If one number is 16, find the other.

Q10.

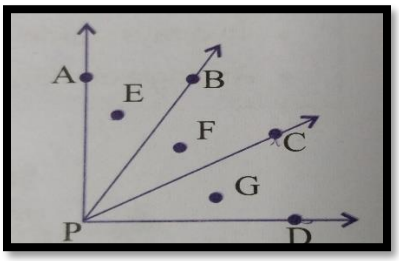

Name

i. All angles formed in the figure.

ii. Name a point which is both in the interior of $\angle APB$ and $\angle APC$.

Q11. Mrs. Soni donated 25 coolers to a children home. If the cost of each cooler is Rs 4775, find the money spent on coolers by Mrs. Soni.

SECTION-D (2x5=10)

<u>CASE STUDY BASED QUESTIONS</u>

Q12.

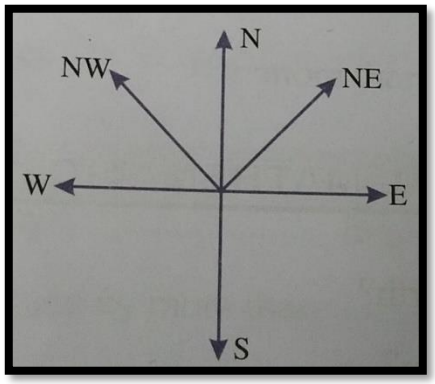

In the given figure, four main directions are shown as N(North), S(South), W(West) and E(East): Two more directions, NW and NE are shown.

Based on the above, answer the following questions by selecting the correct option.

i. How many right angles are there between **North** and South?

a. 1 b. 2 c. 3 d. 4

ii. How many right angles are there between North and West in clockwise direction?

a. 3 b. 2 c. 5 d. 1

iii. How many right angles are there between West and South in anticlockwise direction?

a. 1 b. 2 c. 3 d. 4

iv. How many right angles are there between NEand NW?

a. 2 b. 3 c. 4 d. 1

v. Three right angles equals to

a. 90° b. 180° c. 270° d. 360°

Q13.

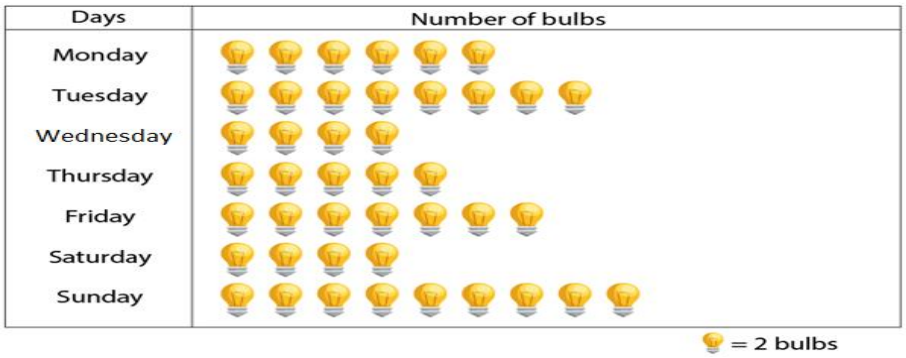

The sale of electric bulbs on different days of a week is shown below:

Observe the pictograph and answer the following questions:

i. How many bulbs were sold on Friday?

a. 10 b. 12 c. 14 d. 16

ii. On which day maximum number of bulbs were sold?

a. Sunday b. Monday c. Friday d. Tuesday

iii. If one bulb was sold at the rate of Rs 10, what was the total earning on Sunday?

a. Rs 40 b. Rs 90 c. Rs 180 d. Rs 100

iv. Can you find out the total earning of the week?

a. Rs 860 b. Rs 430 c. Rs 200 d. None

v. If one big carton can hold 9 bulbs. How many cartons were needed in the given week?

a. More than 7 b. More than 8 c. More than 9 d. More than 10

SANT NIRANKARI PUBLIC SCHOOL SAMPLE PAPER
SESSION (2023-2024)
SUBJECT – SOCIAL SCIENCE
CLASS-VI

M.M: 60
General instructions:
1. Read the question paper carefully.
2. The question paper has been divided into two sections:Section A-
Objective (20 marks)
Section B- Subjective (40 marks)
3. Both sections are compulsory.

SECTION – A (20 MARKS)

Q1. Fill in the blanks: **(1x5= 5Marks)**

i. The period of man's past for which we have no written records is called_____.
ii. The government in India works at _____ levels.
iii. The Gram Panchayat is elected for a period of _____ years.
iv. The planet which is knows as Evening or Morning star _____.
v. Tropic of _____ lies in the Sothern Hemisphere.

Q2. State whether True or False: **(1x5= 5Marks)**

i. Humans started cultivation in Neolithic age.
ii. Iron was the first metal discovered by humans.
iii. Urdu is an Indo-European language developed under Persian rule.
iv. Full moon is also known as Akash Ganga.
v. Kshatriyas were the traders, farmers and craftsmen.

Q3. Answer the following questions in one word: **(1x5=5 Marks)**

i. Who wrote the book named 'Indica'?
ii. Who has all the power in an absolute monarchy?
iii. When was the Universal Declaration of Human Rights adopted by the UN?
iv. Name the person who is a non-elected member of the Gram Panchayat.
v. Name the district level organ of local government.

Q4. Match the following: **(1x5=5 Marks)**

i. Democracy	a) Great Bear
ii. Jawahar Lal Nehru	b) Equator
iii. Longest latitude	c) Rule by the People
iv. Torrid	d) Discovery of India
v. Ursa Major	e) Heat zone

SECTION B (40 MARKS)

Q5. Define the following: **(1X3=3 Marks)**

i. Chronology
ii. Archeologist
iii. Chalcolithic Age

Q6. Draw any one of the following diagram: **(3X1=3 Marks)**

i. Cycle of seasons
ii. Change of day and night

Q7. Look at the following pictures and answer the questions: **(1x2=2Marks)**

i.

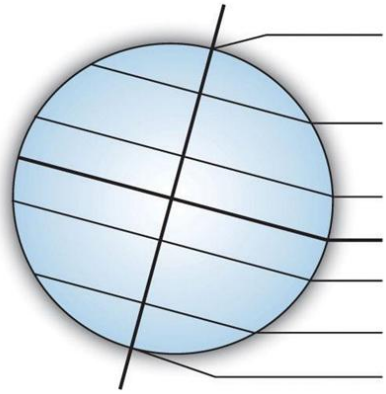

Name the important latitudes with their degrees.

ii.

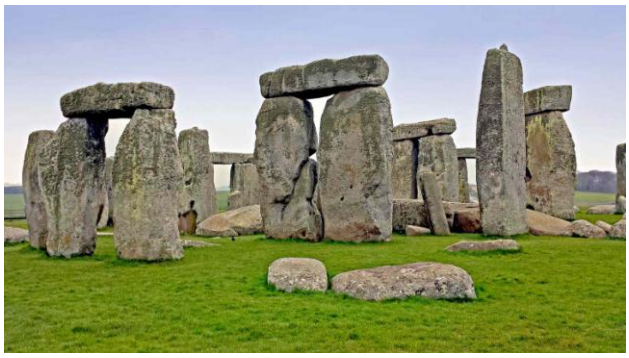

Describe the following picture:

Q8. Read the case study given below and answer the following questions: **(3x2=6 Marks)**

A. A Harappan city was a very busy place. There were people who planned the construction of special buildings in the city. These were probably the rulers. It is likely that the rulers sent people to distant lands to get metal, precious stones, and other things that they wanted. They may have kept the most valuable objects, such as ornaments of gold and silver, or beautiful beads, for themselves. And there were scribes, people who knew how to write, who helped prepare the seals, and perhaps wrote on other materials that have not survived.

Besides, there were men and women, craftspersons, making all kinds of things — either in their own homes, or in special workshops. People were travelling to distant lands or returning with raw materials and, perhaps, stories. Many terracotta toys have been found and children must have played with these.

i. The people who planned the construction of the cities were:

a) Rulers b) Scribes c) Travelers d).None of them

ii. The scribes were the people who could_____.

a). Construct b) Play c) Read and write d) Rule

iii. What did the craftspersons do?

B. After their arrival, the Aryans settled in the region of the declining Indus Valley Civilisation, i.e., around the river Indus in Punjab. This is proved by the fact that the rivers Kurman, Kabul and the western tributaries of the Indus are mentioned in the Rigveda. Gradually, they moved eastwards along the river Ganga. Finally, they settled in the region between the rivers Ganga and Yamuna- the area known as the Ganga-Yamuna Doab. The Aryans brought with the horses and chariots. They subjugated the original inhabitants of the Ganga-Yamuna Doab and reduced them to the status of slaves or dasyus who performed all the menial jobs.

i. Where did the Aryans settled first in India?
ii. What did the Aryans brought with them?
iii. Who were called Dasyus?

Q9. Answer each of the following questions in 30-40 words: (2x3=6 Marks)

i. Mention any two features of democracy.
ii. Define rotation. What is the speed of rotation at the Equator?

Q10. Answer each of the following questions in 40-60 words: (3x2=6 Marks)

i. Describe any three functions of gram panchayat.
ii. What was the use of seals in the Harappan Civilisation?

Or

What was the Great Bath? Describe its features.

Q11. Answer the following questions in detail: (5x2=10 Marks)

i. How is summer solstice different form winter solstice?

ii. State some instances of diversity in our country.

Q10. Mark the any four Neolithic sites on the outline map of India. (0.5x4=2 Marks)

i. Mehergarh ii. Chirand iii. Burzahom iv. Paiyampalli

v. Utnur vi. Nagarjunakonda

SANT NIRANKARI PUBLIC SCHOOL, GOVIND PURI
SAMPLE PAPER
SUBJECT- SCIENCE
CLASS- VI

TIME: 3 Hrs **M.M: 60 Marks**

General Instructions:

- Section A is objective and is of 36 Marks
- Section B is subjective and is of 24 Marks
- All questions are compulsory

SECTION-A (OBJECTIVE)

Q1. Choose the correct option:- (1x12=12M)

i. Which of the following is the quickest source of energy?
a) Starch b) Proteins
c) sugar d) fats

ii. Which of the following is an energy giving food?
a) Pulses b) Wheat
c) Spinach d) Vegetables

iii. Citrus fruits are a rich source of _____.
a) Vitamin D b) Vitamin C
c) Vitamin A d) none of these

iv. Motion which repeats itself after regular time intervals is called _____ motion.
a) circular b) rotational
c) periodic d) none of these

v. The basic standard unit of length is :
a) Kilometre b) metre
c) centimetre d) millimetre

vi. _____ emit light naturally.
a) candles b) electric bulbs
c) lamps d) stars

vii. Objects through which light can pass partially are called _____ objects.
a) opaque b) Transparent
c) translucent d) none of these

viii. Which part of flower turns into a fruit?
a) Sepal b) anther
c) stigma d) ovary

ix. Reticulate Venation is not found in :
a) mango b) peepal
c) canna d) plum

x. _____ maintains balance of oxygen and carbon di oxide in nature.
a) Respiration b) Photosynthesis
c) green house gases d) Both (a) and (b)

xi. Underwater plants have:
a) stomata on the upper surface of their leaves
b) stomata on underside of their leaves
c) stomata on both surface of leaves
d) no stomata

xii. Due to presence of which gas in air does lime water turn milky?

a) oxygen b) nitrogen

c) carbon dioxide d) methane

Q2. Fill in the blanks:- (1X6=6M)

i. is caused by the deficiency of Vitamin D.
ii. Invention of_____made a great change in modes of transport.
iii. _____absorb water and minerals from the soil.
iv. Pollen grain contain _____.
v. Deforestation affects _____ cycle.
vi. Air is _____ on the mountain as compared to plains.

Q3. Answer the following in One word:- (1X6=6M)

i. A vitamin required for maintaining good eyesight.
ii. Motion of a child on a swing.
iii. Fastest thing to travel in universe.
iv. Arrangement of veins in a leaf.
v. Blanket of air surrounding the Earth.
vi. A green house gas.

Q4. State the following statements are true or false (1X6=6M)

i. An athlete will have different food requirements than a school teacher.
ii. You cannot see through a bent tube.
iii. You can see a shadow without the screen.
iv. Flowers are the reproductive organs of plants.
v. The atmosphere helps to maintain the right temperature on the Earth.
vi. A ballon blown with air is heavier than the balloon which is not blown with air.

Q5. Case Study: Read the passage and answer the following questions:

A. The most common instrument to measure length is metre scale. When taking measurements with a metre scale, check the ruler. It should be smooth edges with no missing markings. It should be kept straight along the edges of the object to be measured. (1x3=3M)

i. The most common instrument to measure the length is the:

a) metre scale b) thread

c) compass d) none of these

ii. Which one out of these is a standard unit of measurement?

a) Finger b) fist

c) step d) inch

iii. While making observations, reading should always be taken:

a) from one side b) keeping the eye at an angle

c) keeping the eye straight d) any of these

B. The part of leaf by which it is attached to the stem is called petiole. The broad, green part of the leaf is called lamina.The lines on the leaf are calledVeins. A prominent line in the middle of theleaf is calledthe midrib. Thedesign made byveins in a leaf iscalled the leaf venation. If this design isNet-like on both sides of midrib, thevenation is reticulate. Inthe leaves of grass you might have seen that the veins are parallel to one another. This is parallel venation. (1x3=3M)

i. The middle line of the leaf is called

a) Lamina b) Petiole

c) Vein d) Midrib

ii. **_____ is the green part on the leaf?**

a) Venation b) Midrib

c) Petiole d) Lamina

iii. **When the veins of Leaves of Grass are parallel to each other. It is called_____**

a) Parallel venation b) Reticulate venation

c)Midrib d) None of the above

SECTION-B (SUBJECTIVE)

Q7. Answer the following questions carry 2 marks each - (2X6=12M)

i. Explain the term Balanced Diet.
ii. What is Obesity? How does it harm body?
iii. Draw the diagram of the leaf & label its parts.
iv. What do you mean by periodic motion? Explain with the help of an example.
v. When is a Shadow formed?
vi. Why are plants called the producers of oxygen?

Q8. Answer the following questions carry 3 marks each - (3X4=12M)

i. The distance between Radha's home and her school is 3250 m. Express this distance in km. Also give two examples of land and air transport.
ii. Write an experiment to show that leaves contain starch.
iii. How does a solar eclipse occur? Show with a suitable diagram.
iv. How will you show presence of water vapour in air?

_____

संत निरंकारी पब्लिक विधालय
सैंपल पपेर (2024 -2025)
कक्षा - षष्टं
विषय - संस्कृत

समय - 2 घण्टे
सामान्य निर्देश
इस सैंपल पेपर के सभी प्रश्नो के उत्तर देना अनिवार्य है।

1. निम्नलिखित अनुच्छेद को पढ़कर प्रश्नों के उत्तर लिखें। (5)
एषः मम विद्यालयः अस्ति। अत्र एकः विशालः पुस्तकालयः अस्ति। एकः तरणतालः अपि अस्ति। विद्यालये एकम् विशालं क्रीडाक्षेत्रम् अस्ति। अध्यापकाः स्व विषये निपुणाः सन्ति। अस्माकं प्रधानाचार्यः अनुशासन प्रियः अस्ति। अत्र द्विसहस्र छात्राः पठन्ति।
एकपदेन उत्तरत।
(क) एषः कः अस्ति ?
(ख) विद्यालये एक विशालं किम् अस्ति ?
पूर्णवाक्येन उत्तरत।
(क) प्रधानाचार्यः कीदृशः अस्ति?
(ख) अत्र कति छात्राः पठन्ति?
भाषिक कार्यम्।
(क) 'सन्ति' क्रियापदस्य कर्ता कः?
(ख) 'एकः तरणतालः अपि अस्ति' अस्मिन् वाक्ये क्रिया का?

खण्डः 'ख'

2 मञ्जूषा से उचित पद चुनकर संवाद पूरा करें।(5)
रमेशः हे आदित्य ! त्वं कुत्र गच्छसि ?
आदित्यः हे मित्र! अहम् विद्यालयं(1)_____
रमेशः संध्याकाले त्वं विद्यालये किम् करोषि।
आदित्यः अहम् तत्र(2)_____
रमेशः अहम् अपि (3)_____
आदित्यः शीघ्रम् एव आगच्छत।
रमेशः अहम् अपि तत्र (4)_____
आदित्यः वयम् तत्र(5) _____खेलामः
(मञ्जूषा गच्छामि, खेलिष्यामि, खेलिष्यामि, क्रिकेट-क्रीडाम्, गच्छामि)
3 चित्र देखकर मञ्जूषा से पद चुनकर रिक्तस्थान भरें।(5)
1. रिक्त स्थान पूर्ण करें।
(क)____ सूर्य | (एषः/तौ /तत्)
(ख)_____ जनकः। (ते/तानि/सः)
(iii)_____ गीता। (एतानि/सा/सः)
(घ) _____फलम्। (एते/सः/तत्)

(ङ)_____ रमा। (ताः/सा/एतौ)

4 अर्थ लिखें।(2)

(क) युवाम् -_____

(ख) वयम् -_____

(ग) एते -_____

(घ अयम् -_____

(ड) सा-_____

(मैं, हम सब, तुम दो, वह, ये दो)

5 (एकपदेन उत्तरत।)(5)

(क) के गायतः?

(i) महिले(ii) बाले(iii)अजा:

(ख)का पचति

(ii) माता(ii) कोकिला(iii)छात्रा:

(ग) कौ चरतः?

(i) मृगौ(ii) वनराः(iii) गजा:

(घ) के तिष्ठन्ति ?

(i) सिंहौ(ii) चित्रकाः(iii) अश्वः

(ड) कः पठति ?

(i) अध्यापकौ(ii) शिक्षकः(iii) रामः

6 कर्ता पद लिखे।(5)

(क) शिक्षकः पाठयति।

(ख) गजाः चलन्ति ।

(ग) आचार्याः पाठयन्ति ।

(घ) बालकौ पठतः।

(ङ) लता विकसति।

(च) सारिकाः गायन्ति।

7.एक वाक्य में उत्तर लिखें।(5)

(क) के पाठयतः?

(ख) के क्रीडतः?

(ग) काः पाठयन्ति ?

(घ) कानि विकसन्ति ?

(ड)के हसतः?

8 संख्यावाची लिखत (2)

4,8,2,6

9 धातु रूप (3)

एकवचन	दिववचन	बहुवचन
पठति	_____	पठन्ति
_____	पठथ:	पठथ
पठामि	_____	पठाव:

10 रेखांकित पदों को शुद्ध करें।

(क) छात्राः पठति

(ख) राधा चलन्ति

(ग) जनकः समचार पत्रं पठत:

(घ) अहं विधालयम् गच्छति

11 5 फलो के नाम संस्कृत मे लिखिये (2)

12 5 शरीर के अगो के नाम लिखिये (2)

13 संस्कृत मे अनुवाद कीजिये(2)

1 वह जाता है

2 वे दोनो खाते है

14 मिलान कुरुत(5)

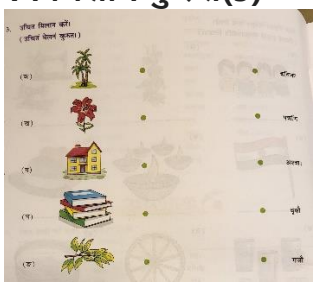

16 चित्र वर्णन करो(5)

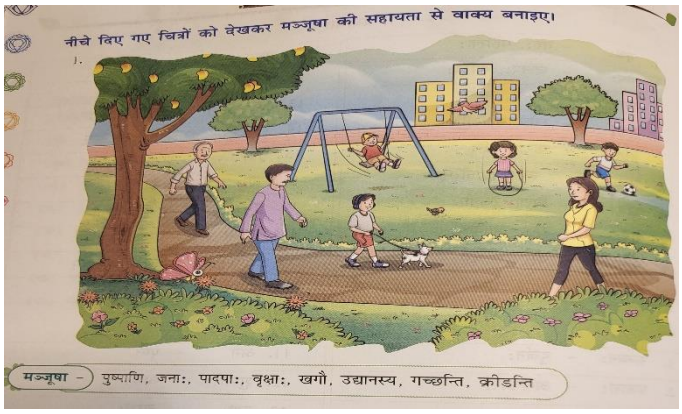

SANT NIRANKARI PUBLIC SCHOOL
SAMPLE PAPER-1
SUBJECT : COMPUTER
CLASS – VI

Chapters: 1,2,3,4,5 **Time 01hr, 30 Mins**

Student Name _____

1. Fill in the blanks: [8*0.5=4]

(In Line , , First, 2, Double tick, Double blue tick ,Draft, Attachment, Filter Paragraph, Merging , Splitting,)

a) Tables are easier to understand as compared to a ----------.

b) You need to select multiple cells for ---------- but single cell for ----------.

c) Default text wrapping of images in MS Word is ----------.

d) By default, the ---------- column is considered as basis for sorting the data.

e) The ---------- operation hides the unwanted data in the data set.

f) The data can be sorted in ---------- directions.

g) A/an ---------- can be sent along with an email message only.

h) ---------- folder holds an email saved to be sent later.

2. Choose the correct answer. [10x0.5=5]

a) Which of the following is not a valid way to insert a table in MS Word document?

a) Draw table ☐ b) Insert table ☐

c) Quick table ☐ d) None of these ☐

b) Which tab is used to apply styles on the table in MS Word?

a) Alignment ☐ b) Format ☐

c) Table Styles ☐ d) Table Tools ☐

c) Anu has a table to store names, birth dates and addresses of 20 persons. What should she do to add hobbies for each person and add details of 5 more persons?

a) Split cells ☐ b) Insert column ☐

c) Insert rows ☐ d) Both b) and c) ☐

d) Which of the following can be viewed from any angle?

a) Icons ☐ b) 3D Objects ☐

c) WordArt ☐ d)SmartArt ☐

e) Pictures, icons, shapes, SmartArt, etc. are collectively called ----------.

a) Illustrations ☐ b) Multimedia ☐

c) Graphics ☐ d) Library ☐

f) Email message to be sent later is saved in which of the following folders?

a)Outbox ☐ b) Draft ☐

c) Inbox ☐ d) Trash ☐

g) Predesigned content to appear at the end of the email message is called ----------.

a) Attachment ☐ b) Bcc ☐

c) Reply ☐ d)Signature ☐

h) Simple formatting of messages in chat is done by the help of which of the following?

a) Markdown ☐ b) Markup ☐

c)Smart drafting ☐ d) Emoticons ☐

i) Rajiv shared his friend's tweet on Twitter with others. His action will be said which of the following?

a) Post ☐ b) Forward ☐

c) Tweet ☐ d) Retweet ☐

j) Which of the following can be created by anyone with least technical knowledge?

a) Website ☐ b) Videos ☐

c) Social media platform ☐ d)Blog ☐

3. Identify the following statements as true or false. Find out the true fact about the false statements. [5 x 1]

a) Pressing tab key inside a table will increase the width of the cell.

b) Splitting a cell may distort the shape of the table.

c) Flowcharts symbols can be inserted using icons library

d) Cropping changes the dimensions of the image.

e) WordArt can be formatted just like other shapes.

4. How will you do the following? [2.5]

i. Insert a table using Insert Table dialog box.

ii. Apply borders on the table.

iii. Crop an image.

iv. Put the image behind the text.

v. Apply fill colour and outline colour on WordArt.

5 . Correct the flow of email message in the following figure: [4.5]

a) Go to Drafts folder. ----

b) Reply the email message. ----

c) Compose the email message. ----

d) Click on attachment and attach files. ----

e) Save the email message to be sent later. ----

f) Download attachment. ----

g) Reopen the email message. ----

h) Click on the email message to read it. ----

i) end the email message. ----

6. Match the terms with their correct explanation [8x0.5= 4]

	Effect		Type
1.	Push	a.	Motion Path animation
2.	Pan	b.	Entrance animation
3.	Peel off	c.	Exciting transition
4.	Bounce	d.	Exit animation
5.	Pulse	e.	Dynamic Content transition
6.	Arcs	f.	Emphasis animation
7.	Turnable	g.	Subtle transition
8.	Float out	h.	3D animation

7. Answer the following questions. [10 x 2 = 20]

1. What is slide transition? List various types of transition effects with one effect name each.
2. What is Animation? List various types of animation effects with one effect name each.
3. What is the use of action buttons?
4. Briefly describe any 3 settings you do while setting up a slide show.
5. List any 3 advantages of email.
6. Briefly, describe the structure of an email message.
7. List any 4 features of instant messaging services and briefly, describe any 2.
8. What are the advantages and misgivings of social media platforms?
9. What do you mean by blogging and video conferencing?
10. What are the steps to split and merge cells in a table?